Name:_____

Compare the integers below using < and > .

-7	<	-3		-48		0	
-25		-26		-13		13	
0		-1		180		-181	
-11		4		-111		-11	
72		-72		-9		2	
-415		-410		-5		-6	